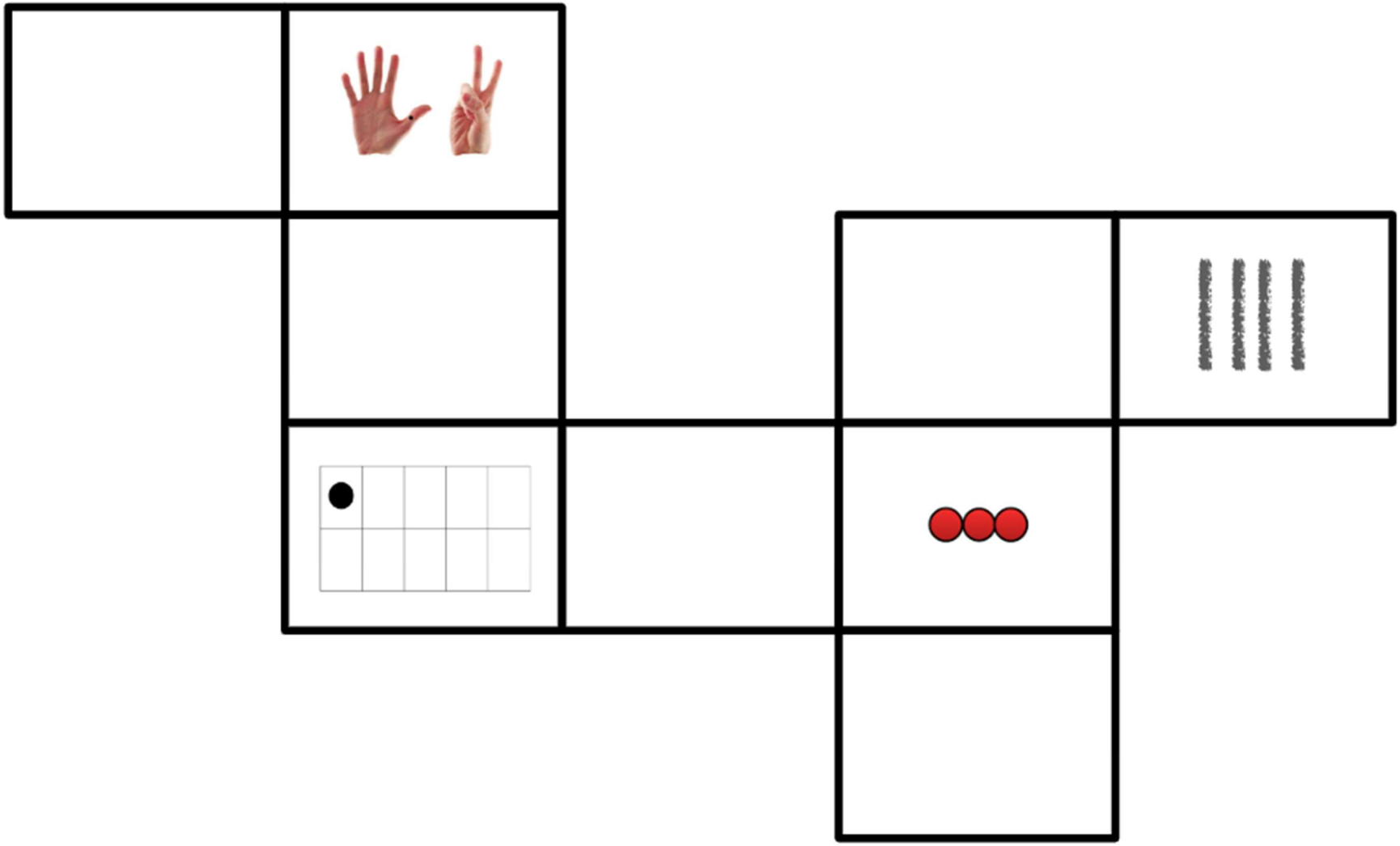

Each row or column adds to 10.
What could go in the boxes?

@MrsUnsworthWTT

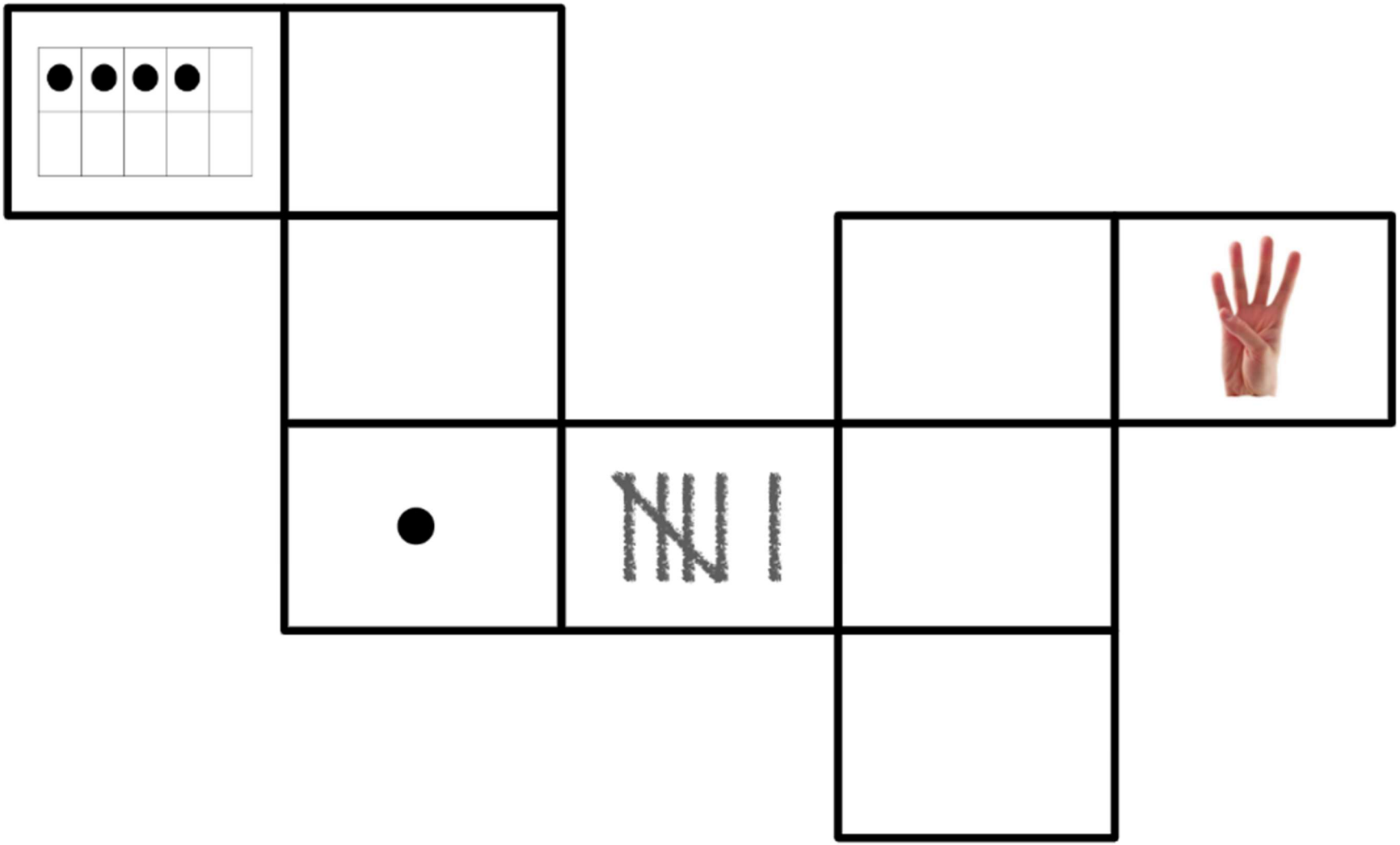

Each row or column adds to 10.
What could go in the boxes?

Adaptation RLM consulting

@MrsUnsworthWTT

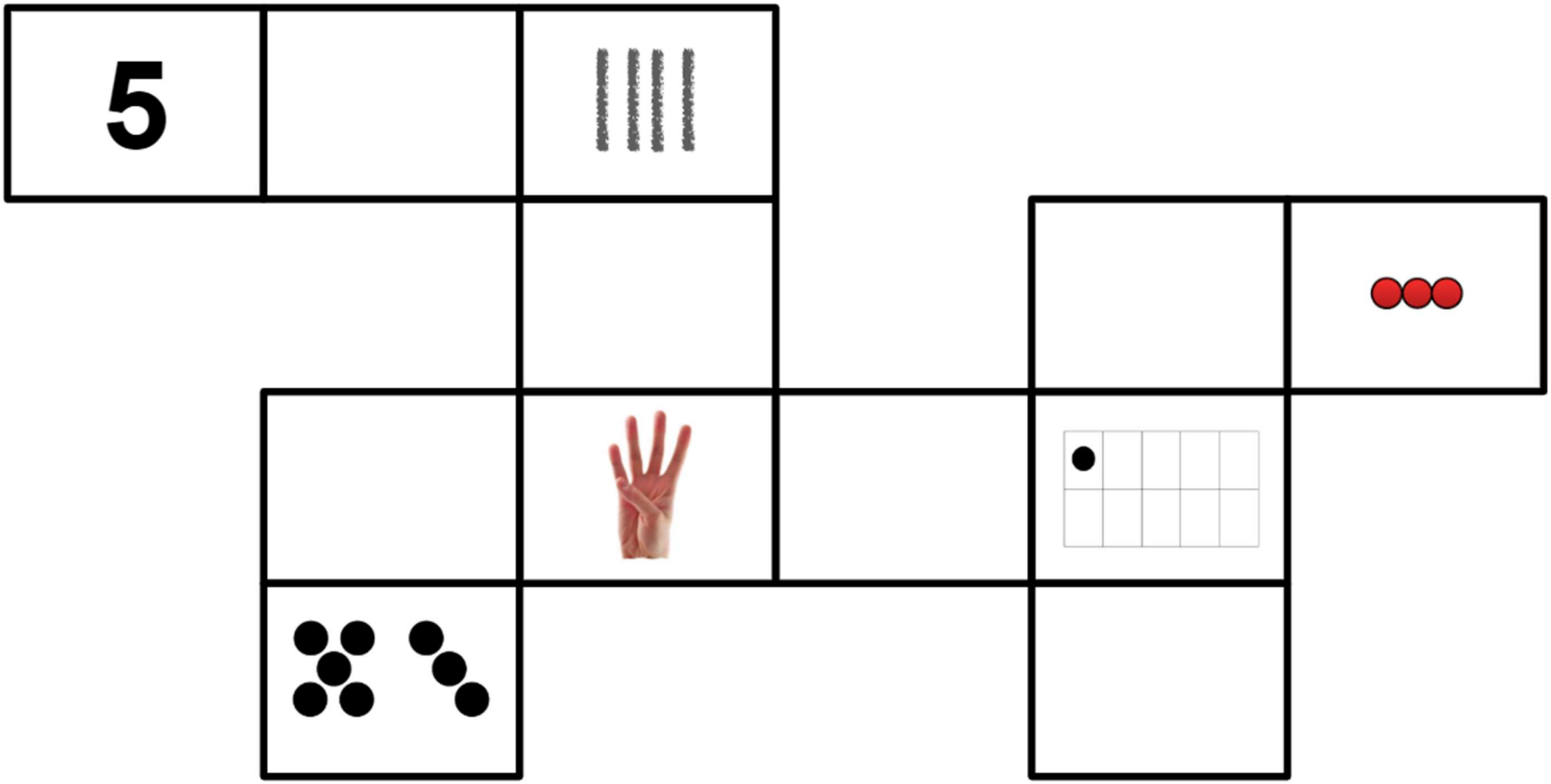

Each row or column adds to 10.
What could go in the boxes?

Adaptation RLM consulting

@MrsUnsworthWTT

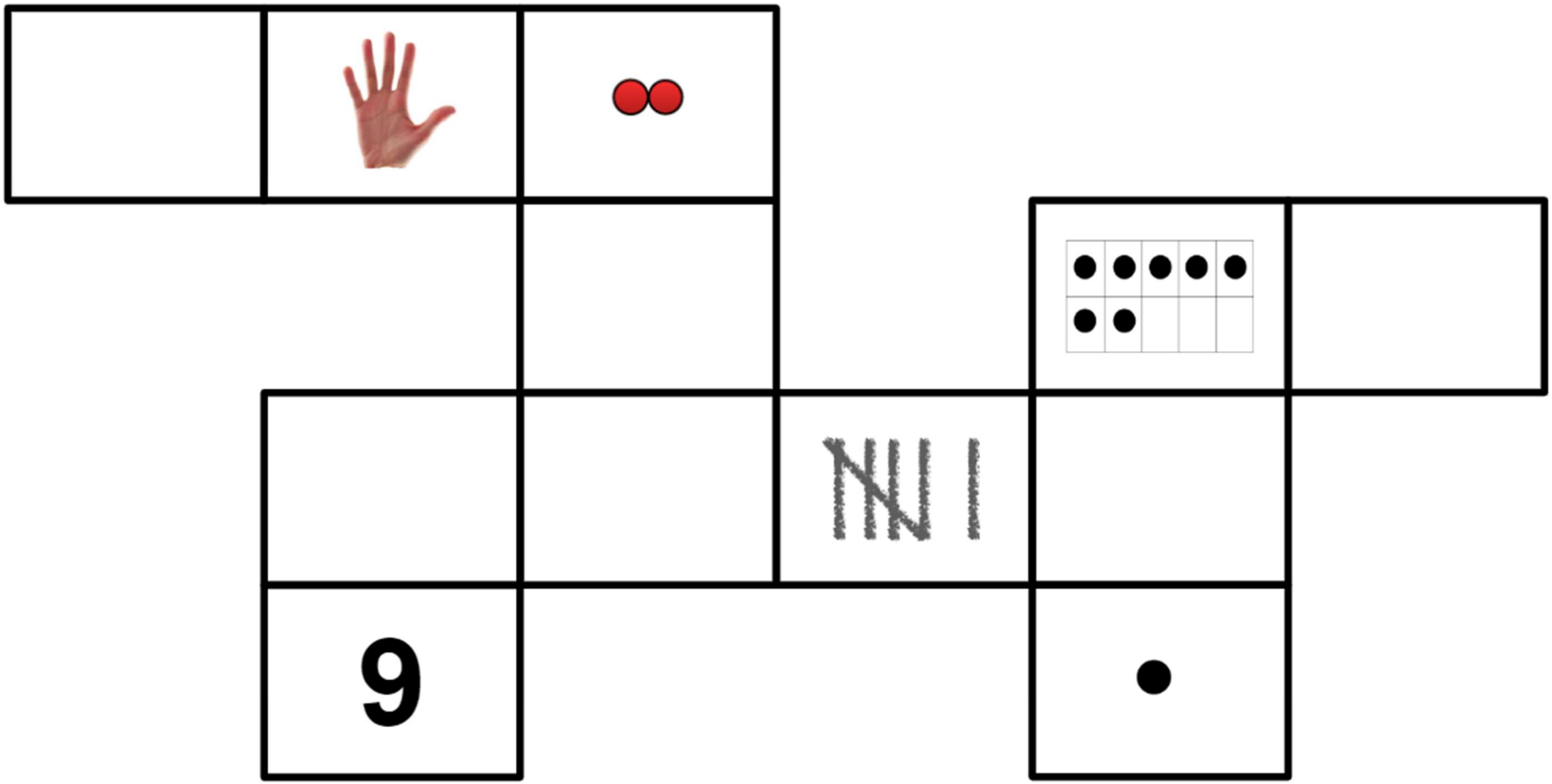

Each row or column adds to 10.
What could go in the boxes?

Adaptation RLM consulting

@MrsUnsworthWTT

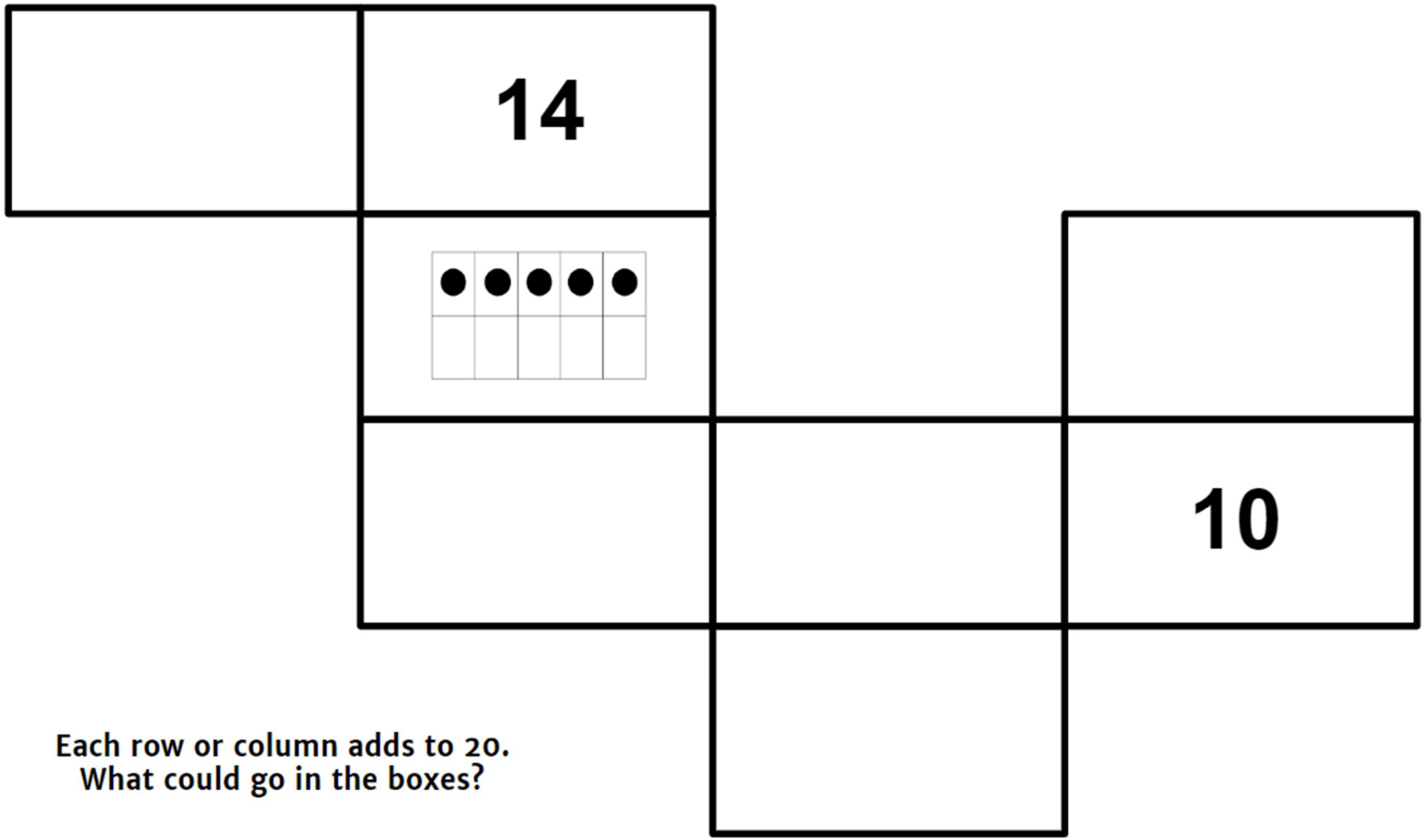

Each row or column adds to 20.
What could go in the boxes?

Adaptation RLM consulting

@MrsUnsworthWTT

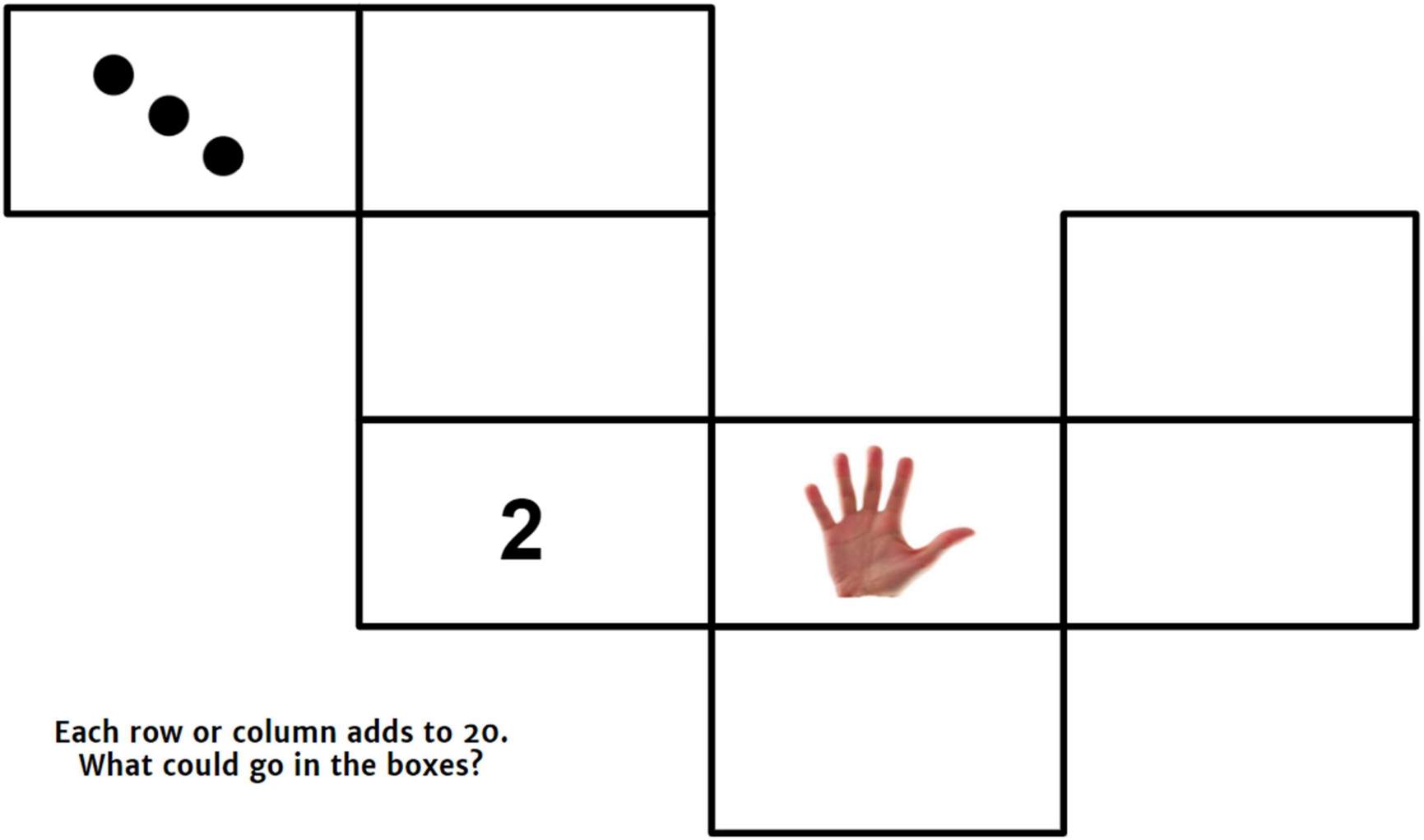

Each row or column adds to 20.
What could go in the boxes?

Adaptation RLM consulting

@MrsUnsworthWTT

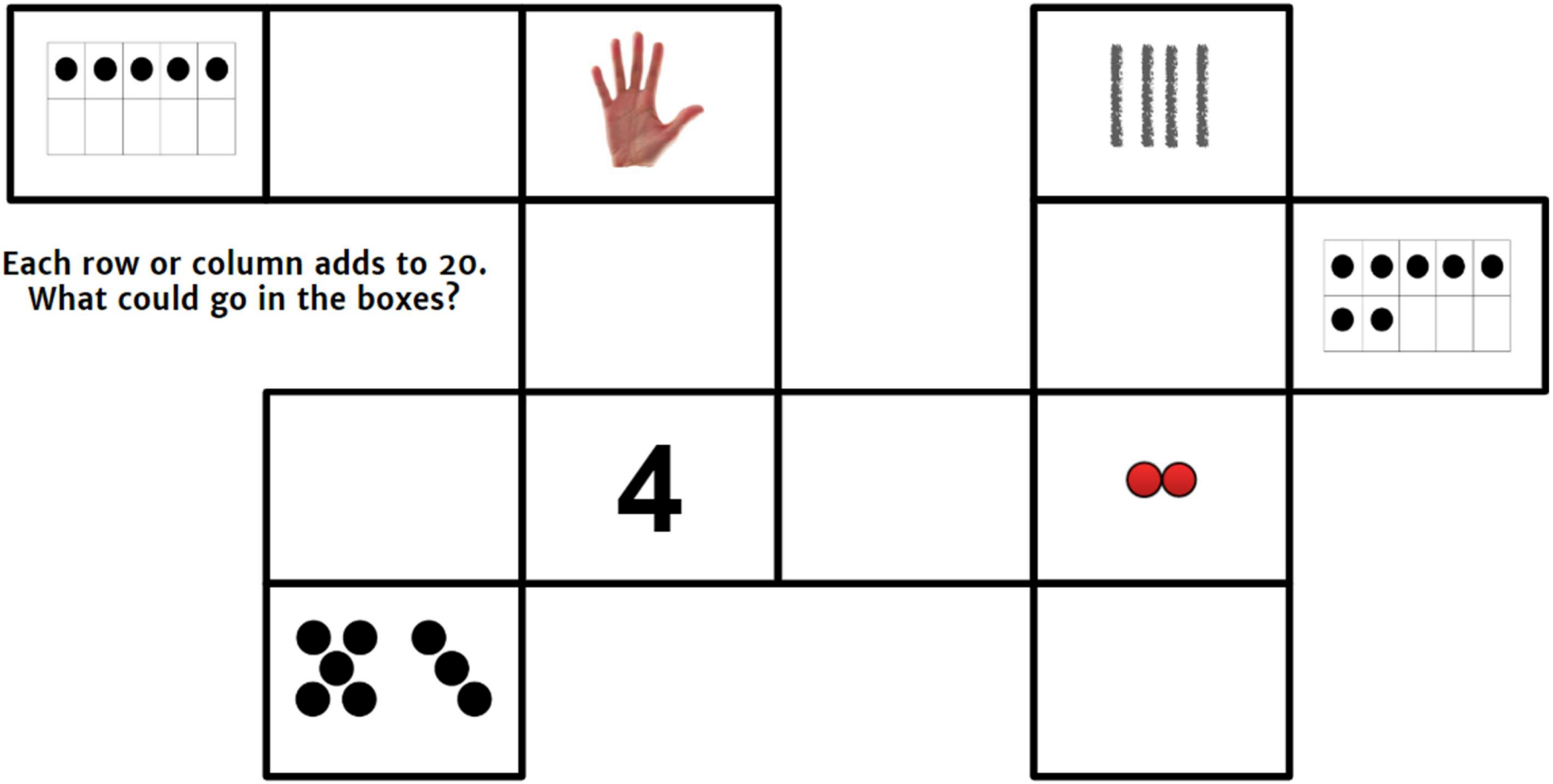

Each row or column adds to 20.
What could go in the boxes?

Adaptation RLM consulting