SPLAT - How many?

How many dots are covered by the splat? The number on the right indicates the total number of dots in the picture.

ex.: 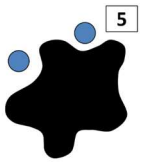

The total is 5. I see 2 blue dots: 5 - 2 = 3

1.

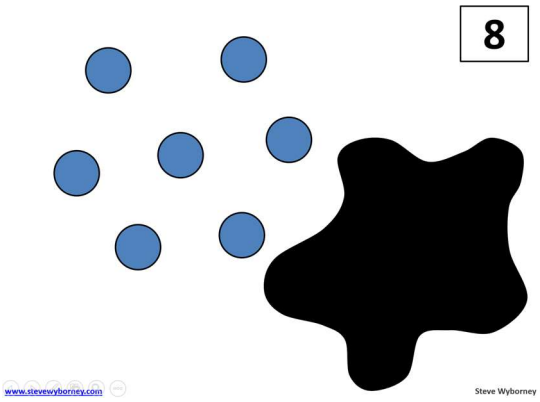

2.

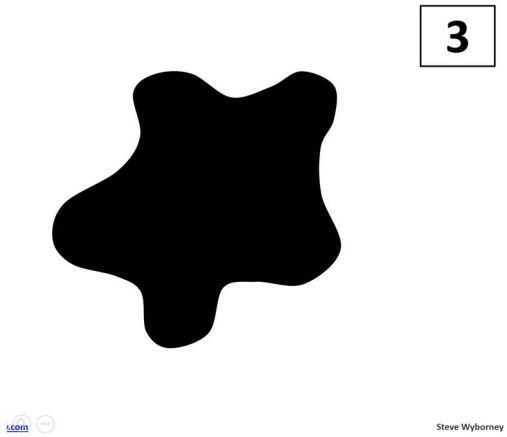

3.

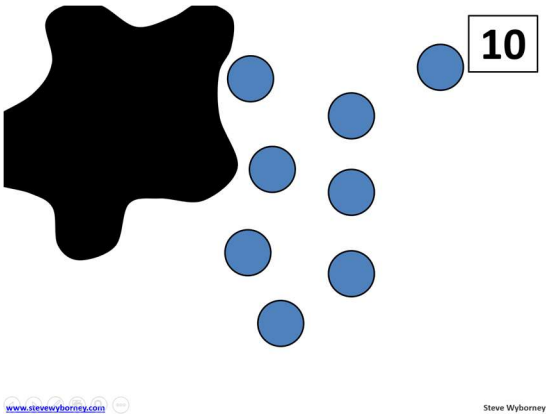
10
www.stevewyborney.com
Steve Wyborney

4.

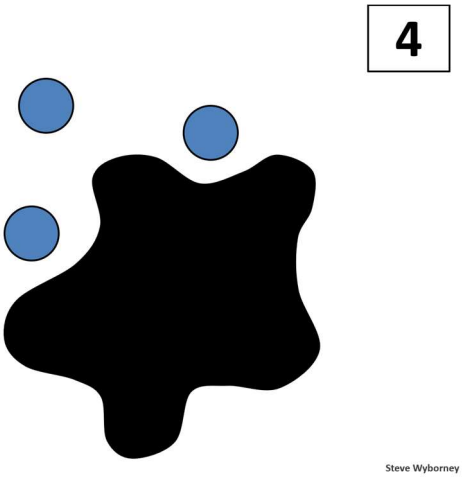
4
Steve Wyborney

5.

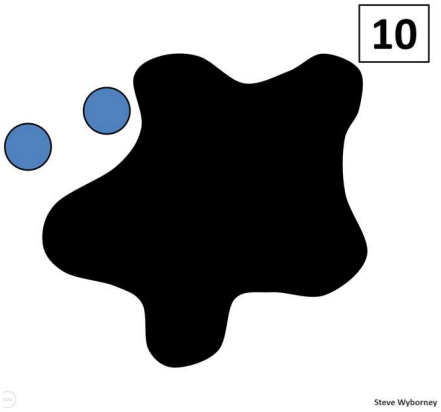
10
Steve Wyborney

6.

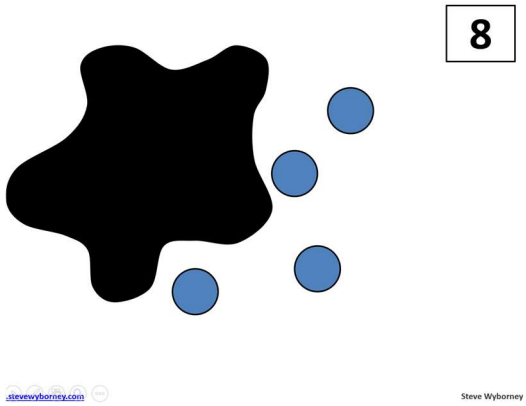
8
.stevewyborney.com
Steve Wyborney

7.

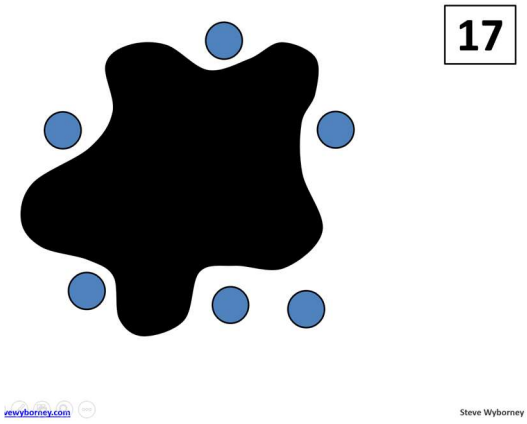
17
ewyborney.com
Steve Wyborney

8.

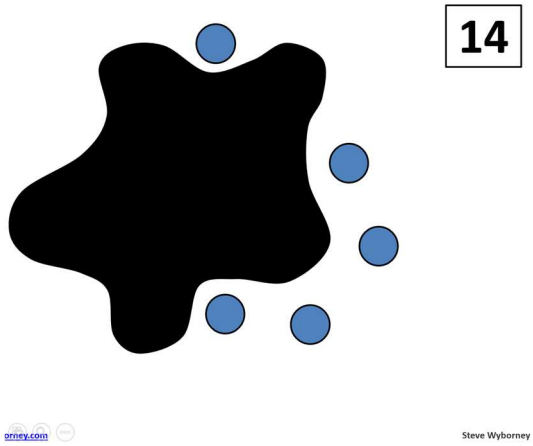
14
orney.com
Steve Wyborney